HOW MANY?

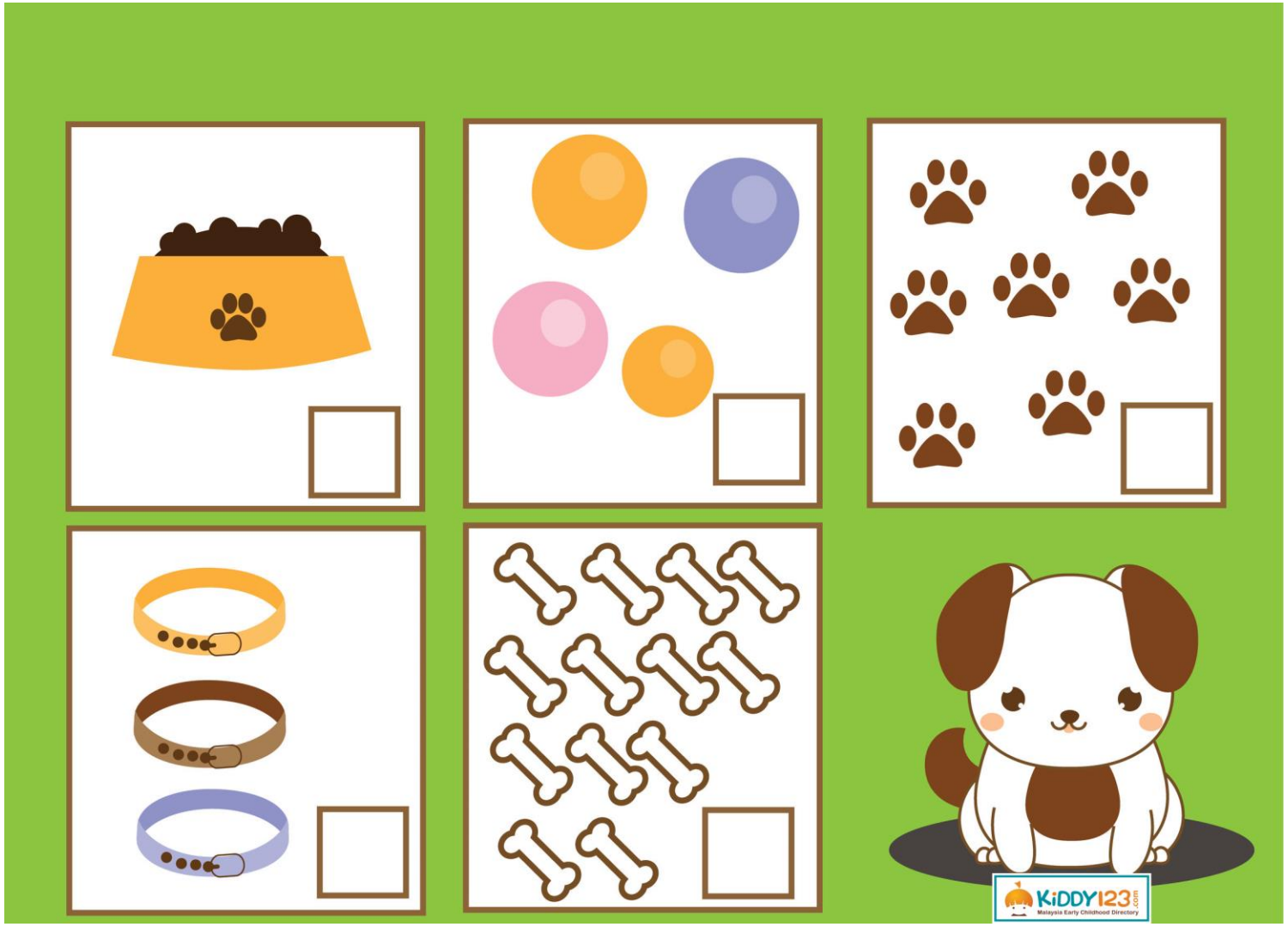

Count and fill in the totals.