HABITATS

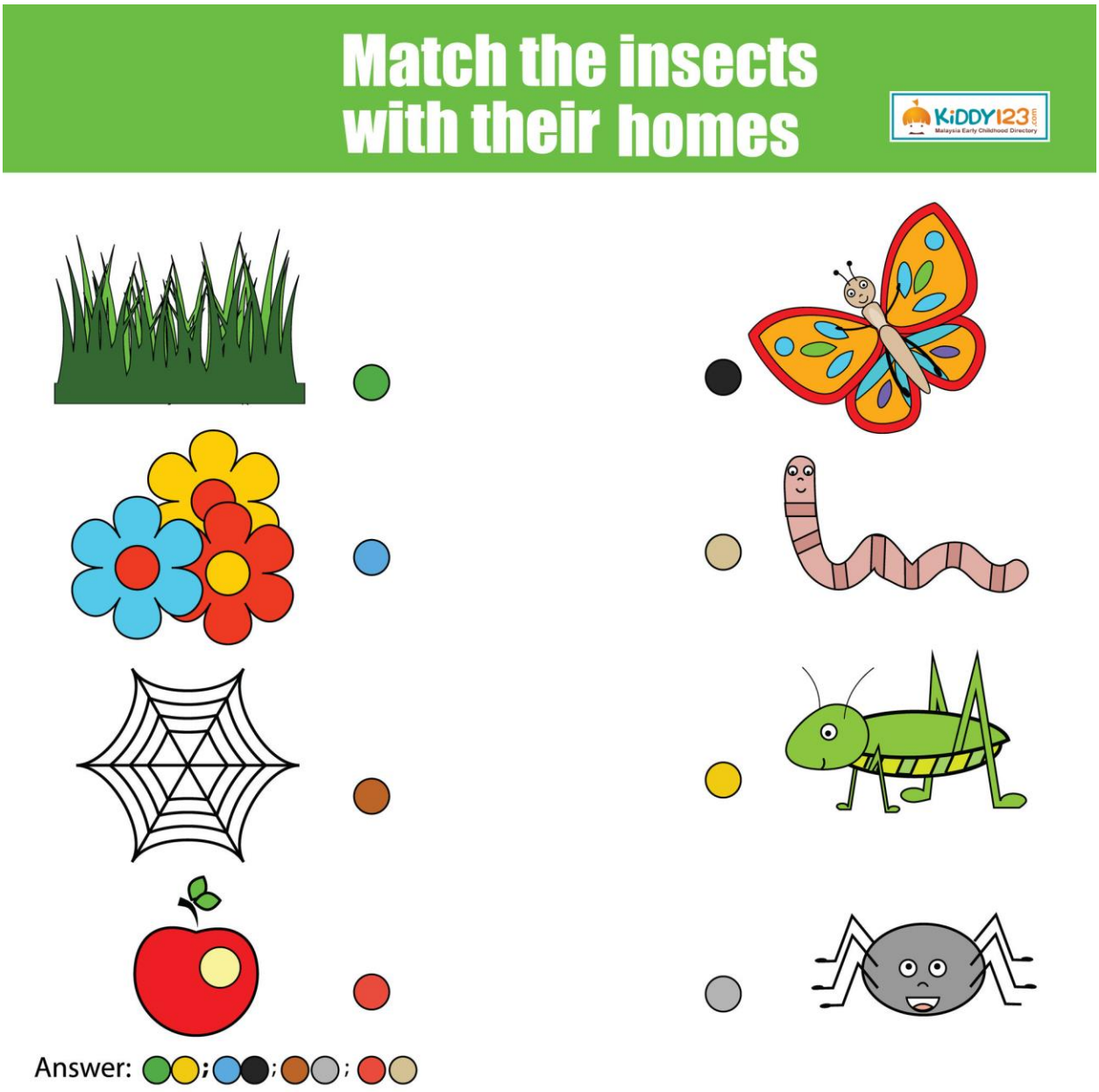
Match the insects with their homes
KiDDY123.com
Malaysia Early Childhood Directory
Answer:

SPACE SET

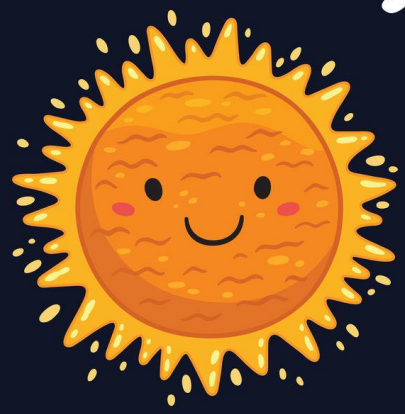

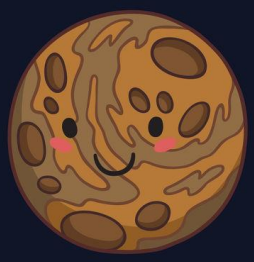

MERCURY

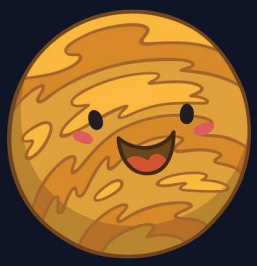

VENUS

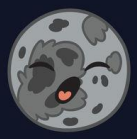

MOON

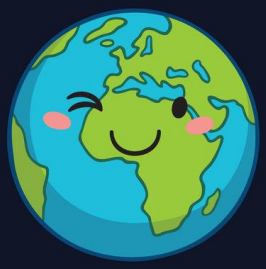

EARTH

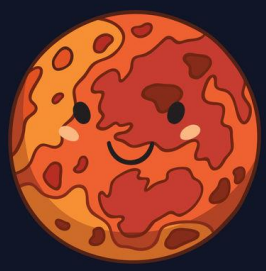

MARS

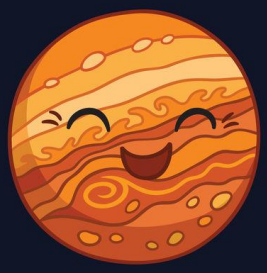

JUPITER

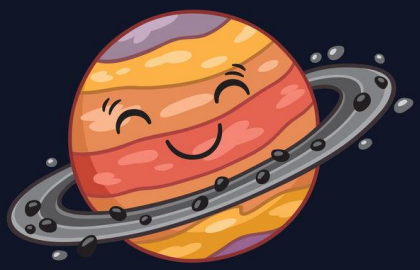

SATURN

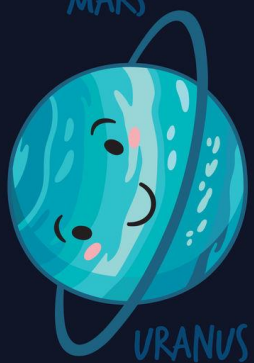

URANUS

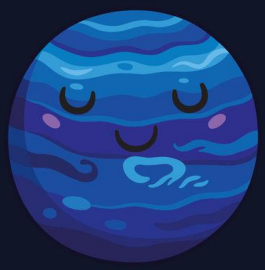

NEPTUNE

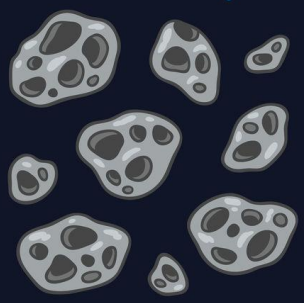

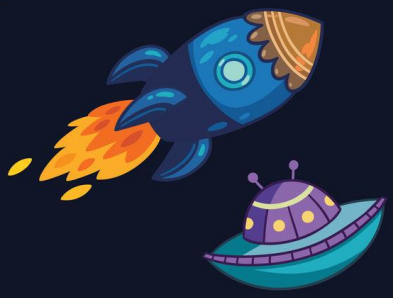

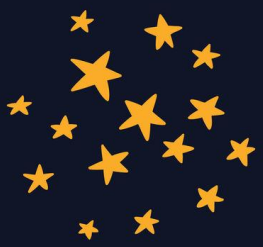

Fill in the names of the planets.

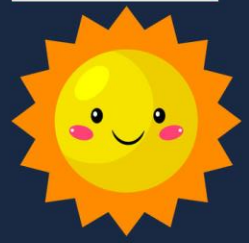
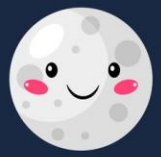
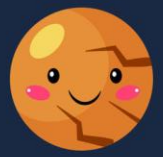
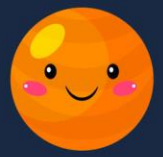
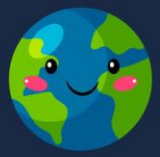
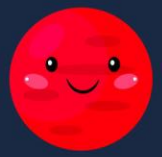

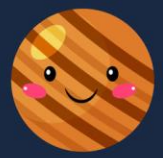
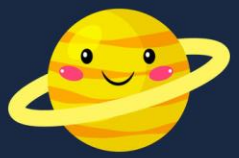
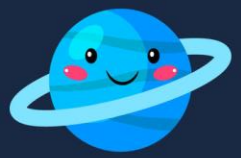
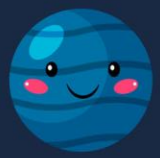

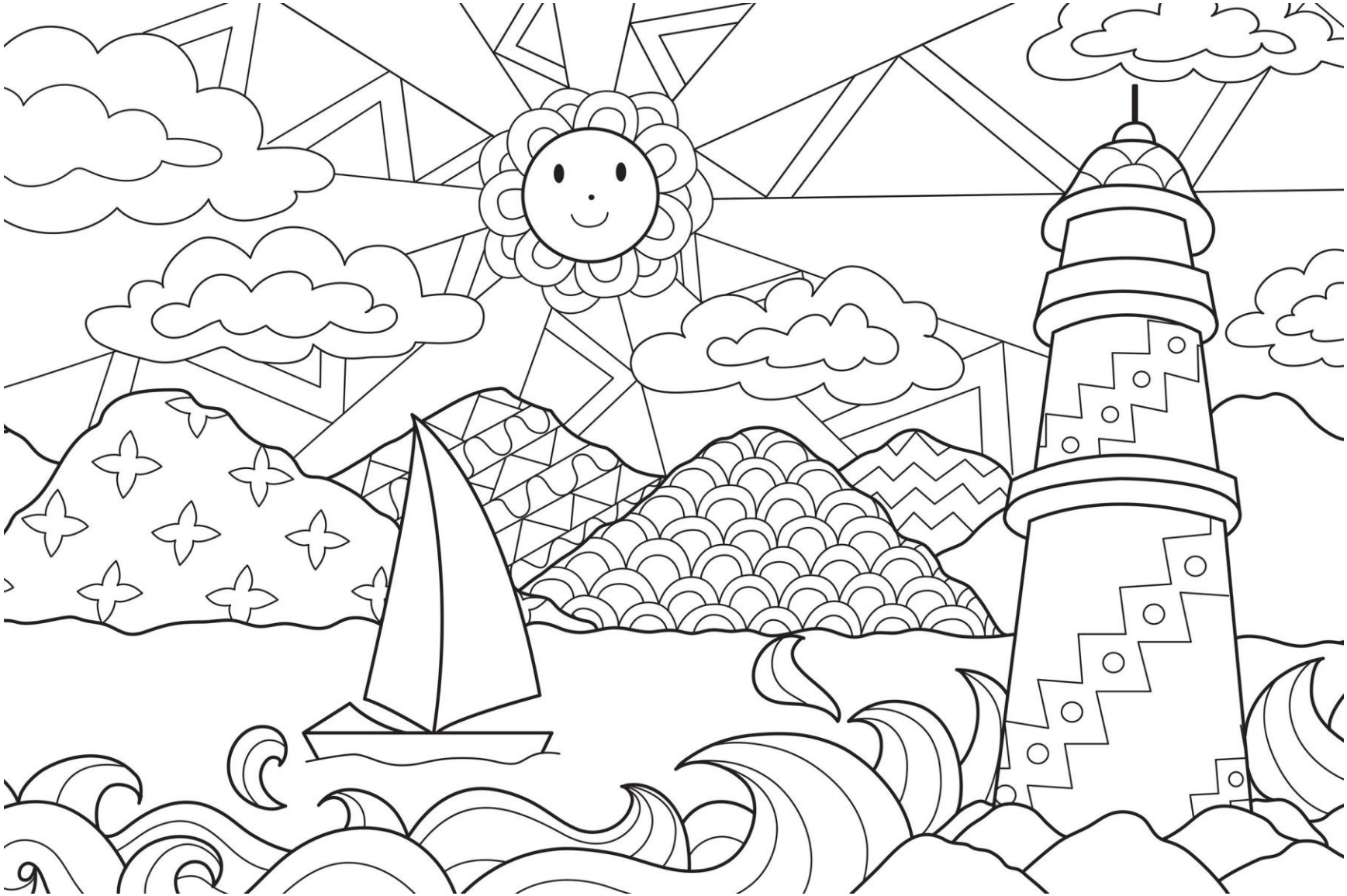

Jupiter | Mercury | Earth | Venus | Uranus

Saturn | moon | Neptune | Mars | sun

www.kiddy123.com © Copyright 2020 All Rights Reserved

Copy the picture

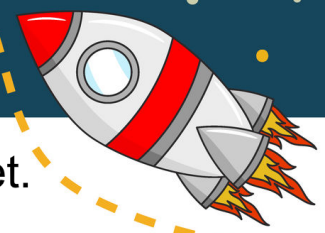

Use the grids as a guidance to draw the rocket.

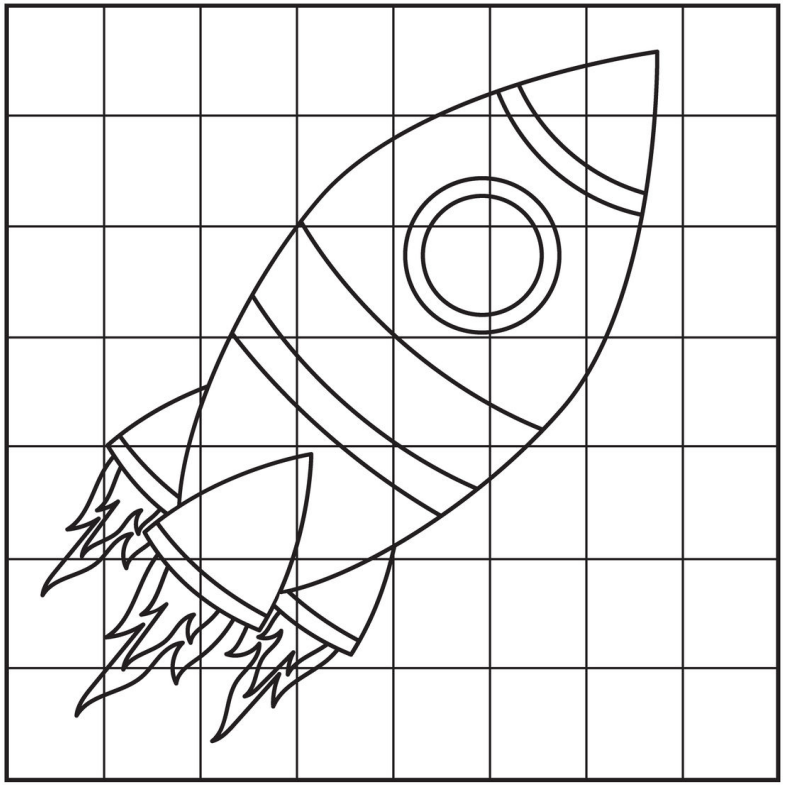

KiDDY123.com
Malaysia Early Childhood Directory

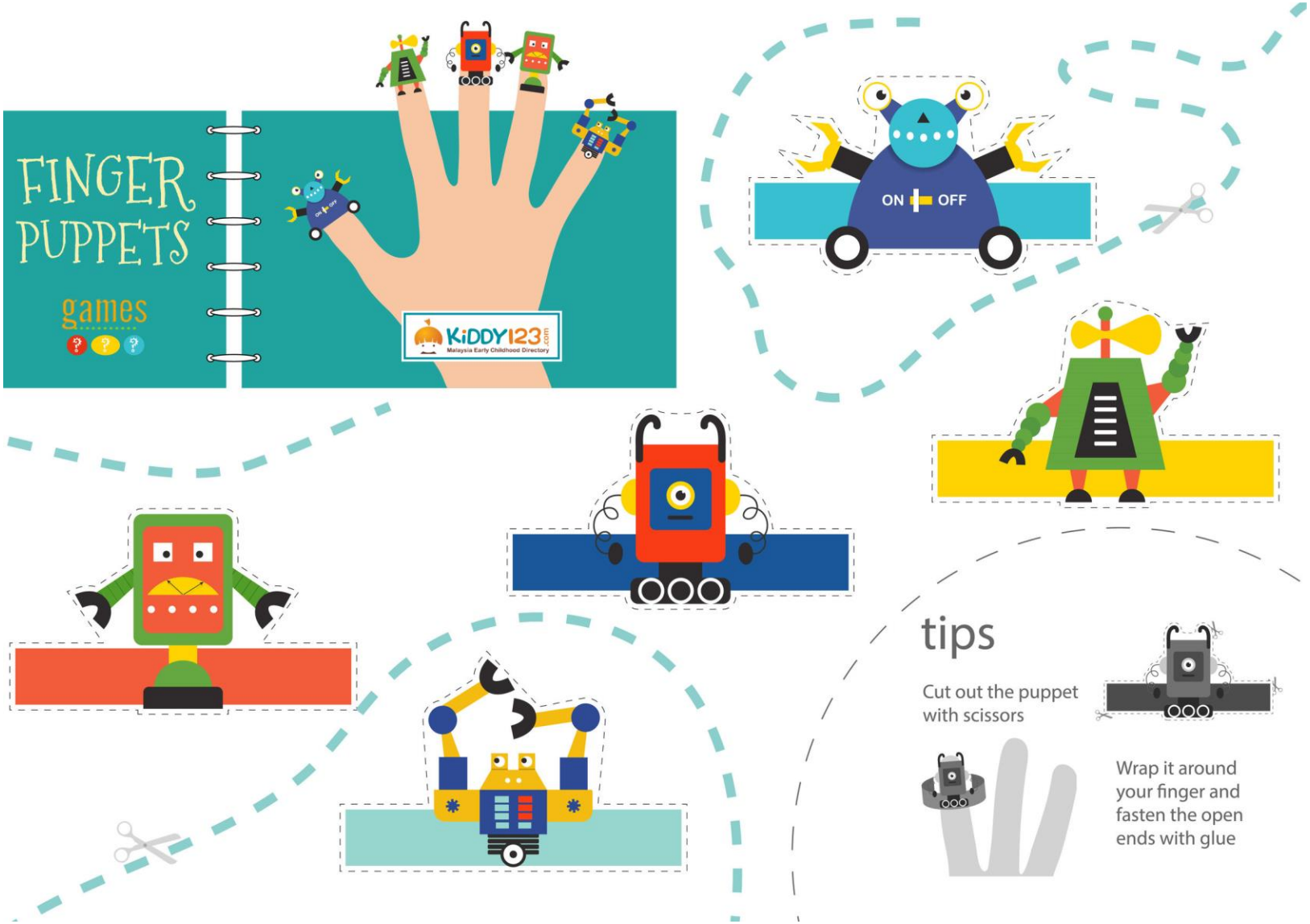

Be creative and tell a story with these finger puppets.

Puzzle game

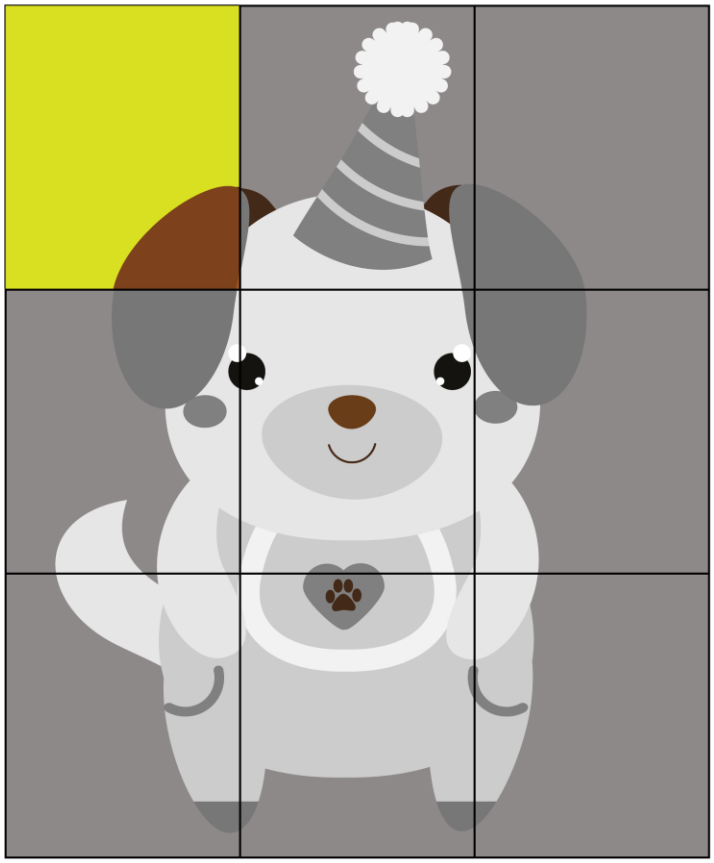

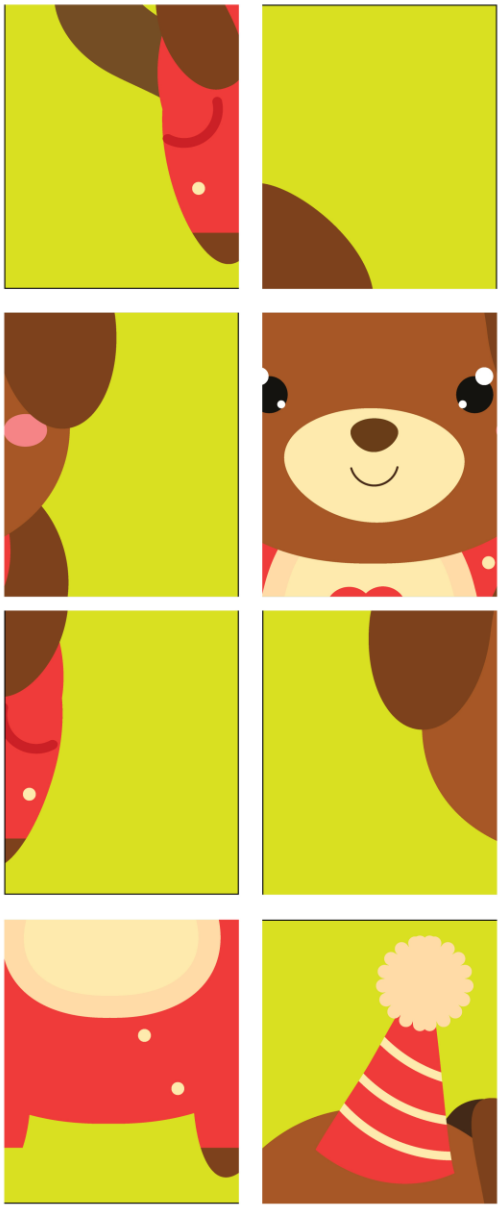

Put the pieces together to form the picture.

www.kiddy123.com © Copyright 2020 All Rights Reserved

MATCH THE PICTURES

LEARNING CARDS

KiDDY123.com
Malaysia Early Childhood Directory

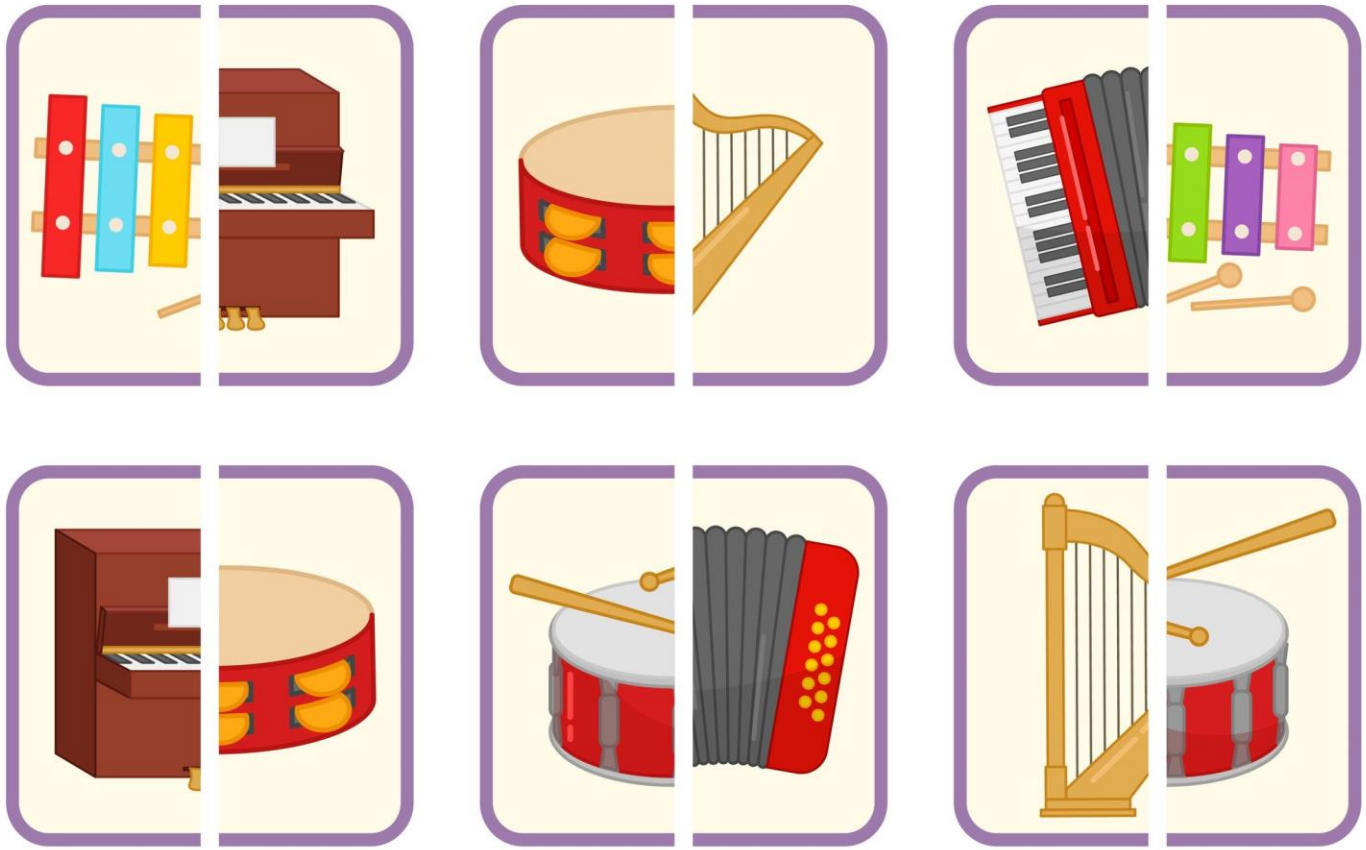

Match the pictures to their correct halves.

Consonant Blends

Directions: fill in the blank with the missing letter.

fr or fl

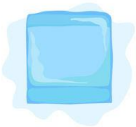
_____ ozen

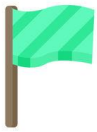
_____ ag

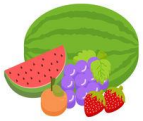
_____ uit

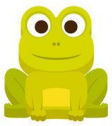
_____ og

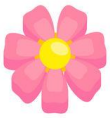
_____ ower

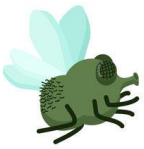
_____ y

gr or gl

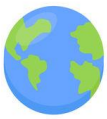
_____ obe

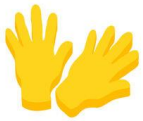
_____ ove

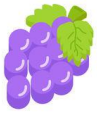
_____ ape

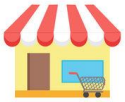
_____ ocery

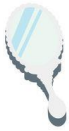
_____ ass

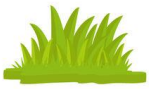
_____ ass

Name_____

WHAT'S THE WORD?

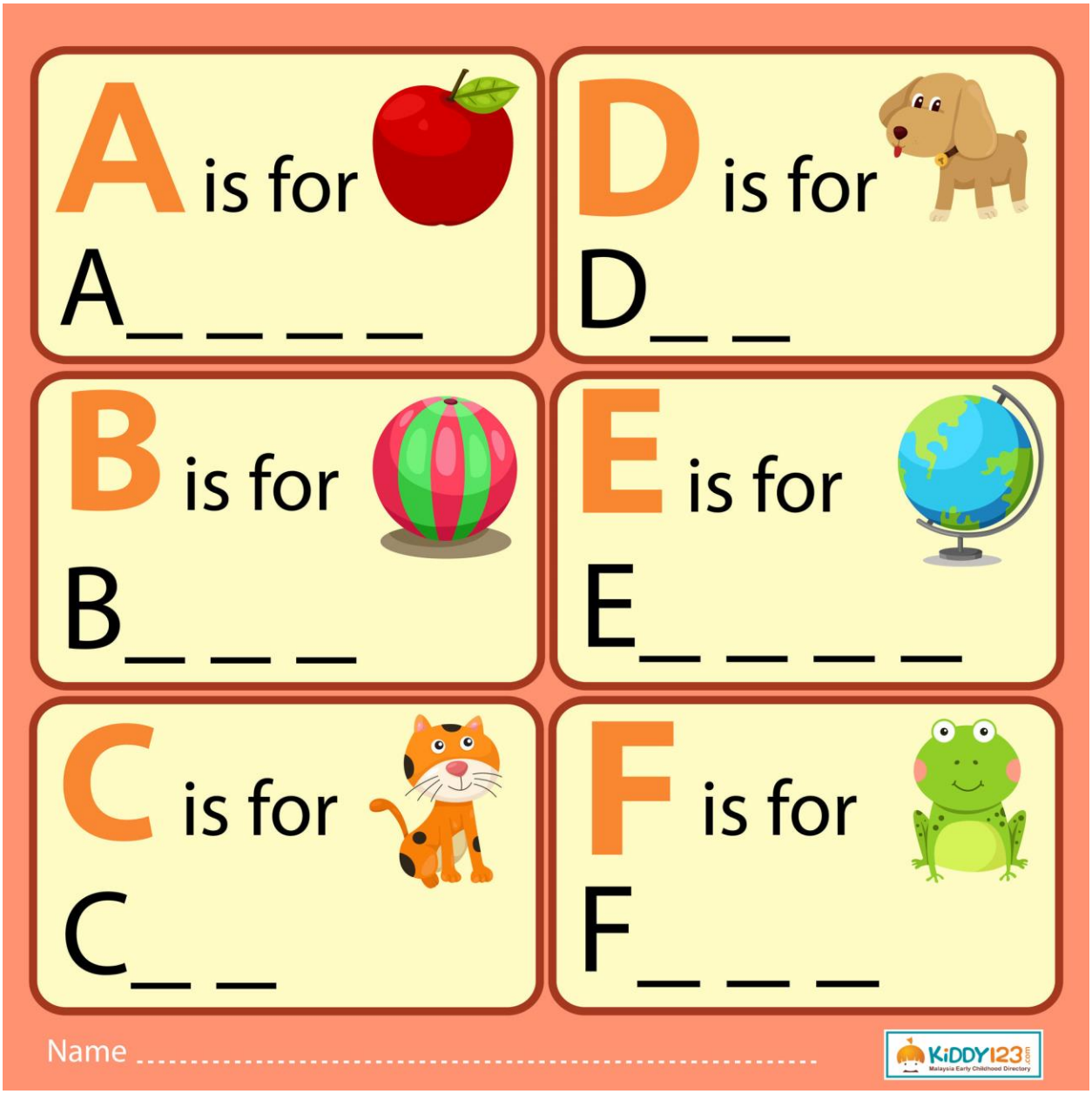

Fill in the blanks to spell the word.

WHAT'S THE WORD?

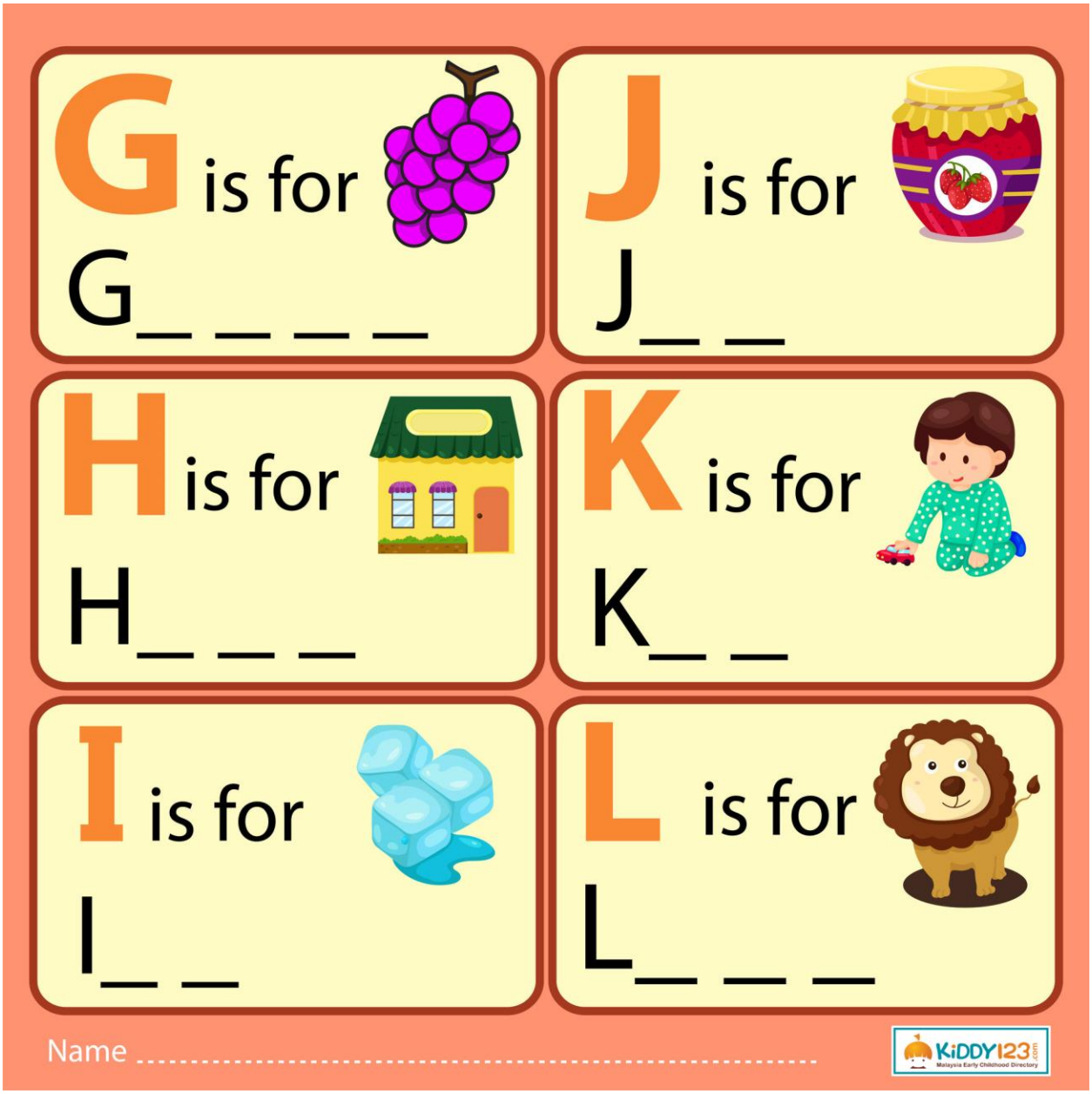

Fill in the blanks to spell the word.

WRITE A STORY

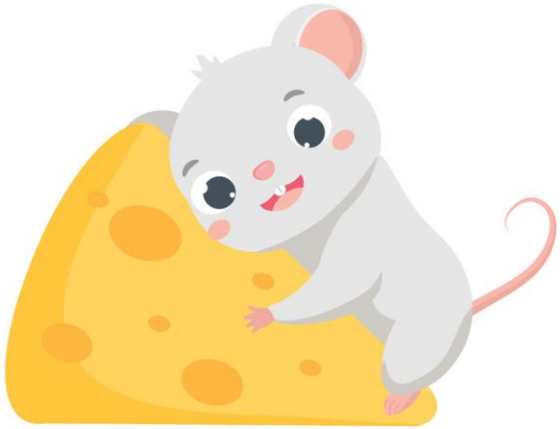

Name_____

Write a story using these words:

mouse
travel
cheese
happy
friend

KiDDY123.com
Malaysia Early Childhood Directory

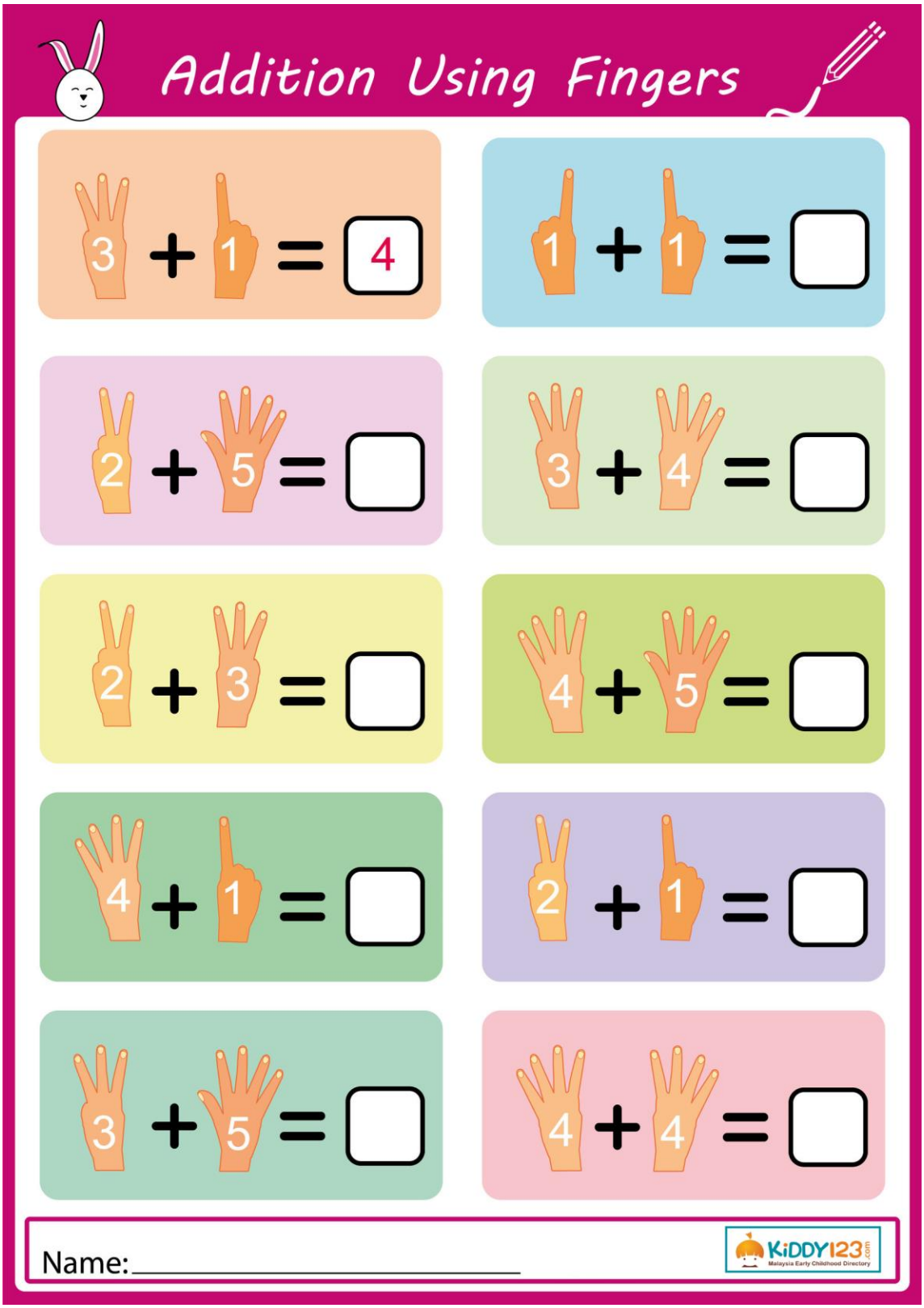

Count using your fingers and write the total in the box.

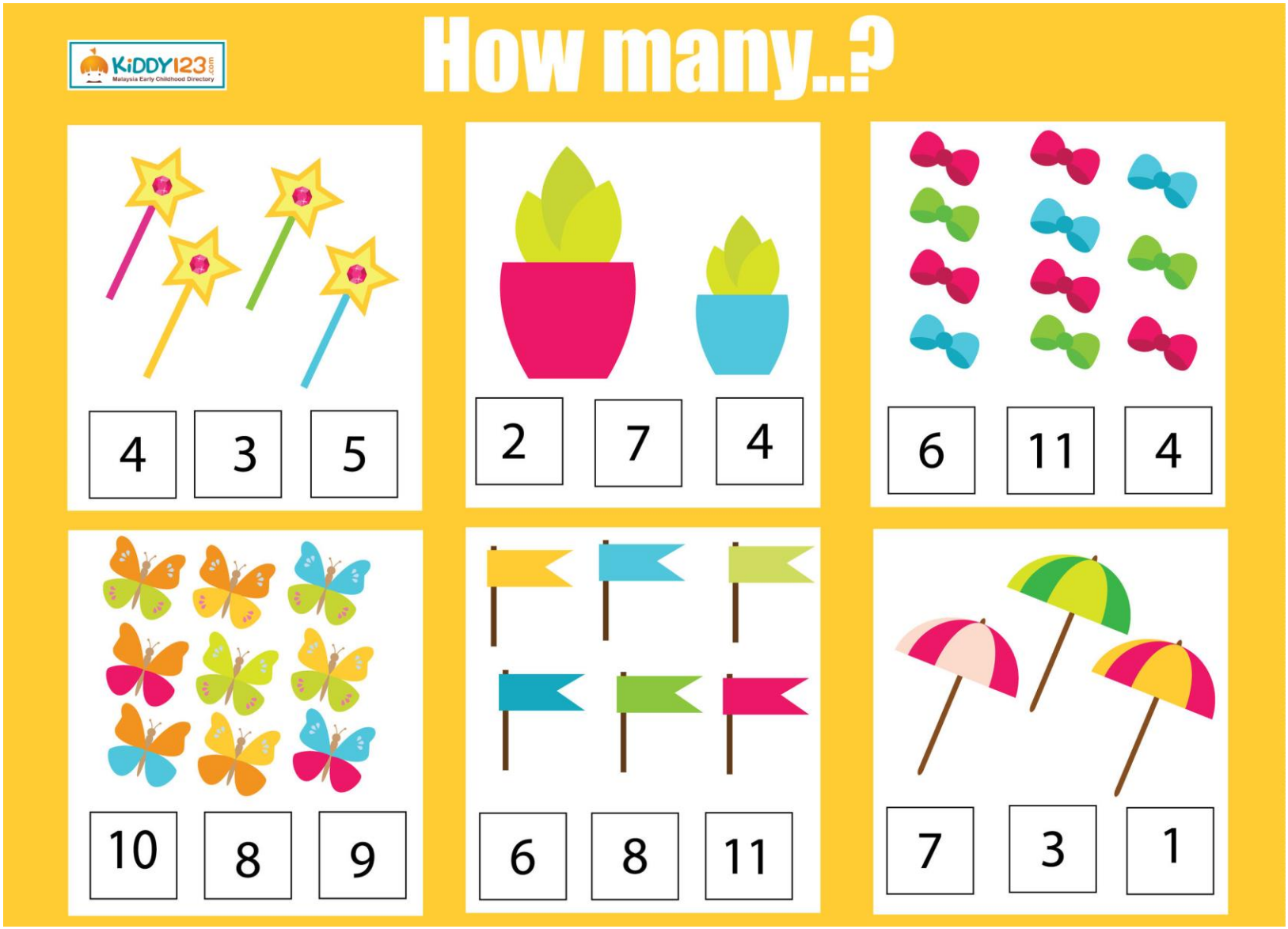

Circle the correct number.

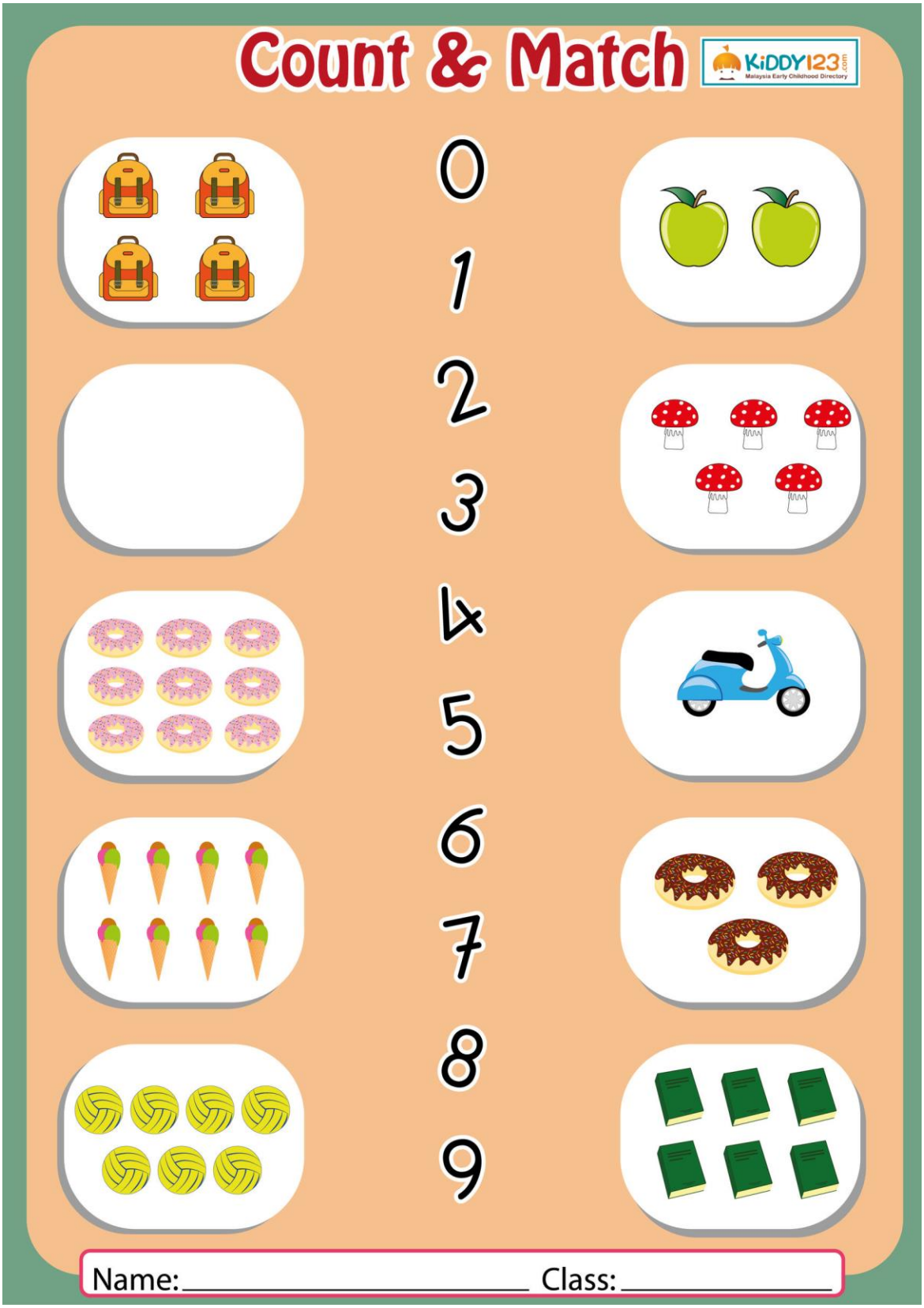

Count and match the objects to the correct number.

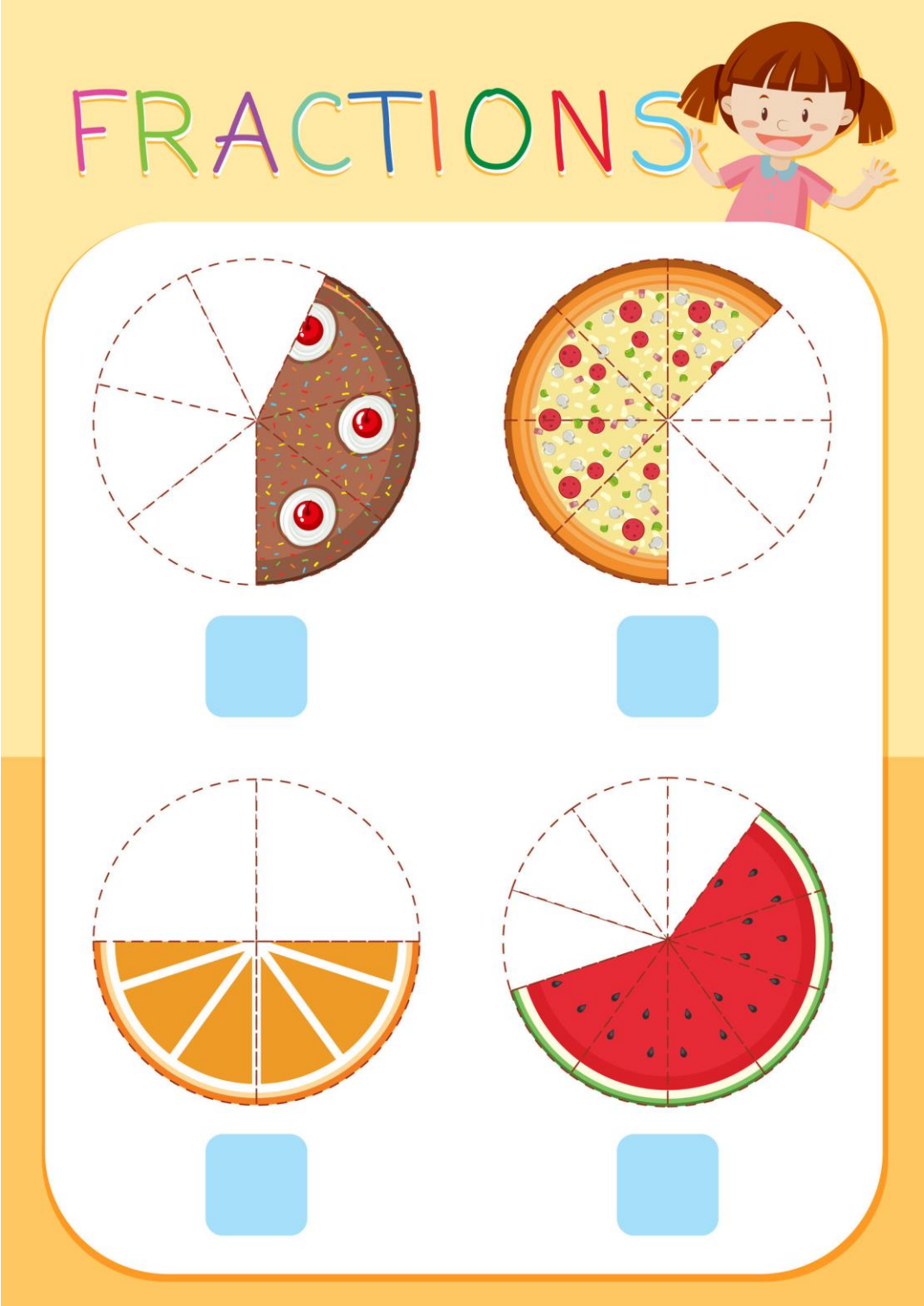

Fill in the blanks with the correct fraction.

www.kiddy123.com © Copyright 2020 All Rights Reserved

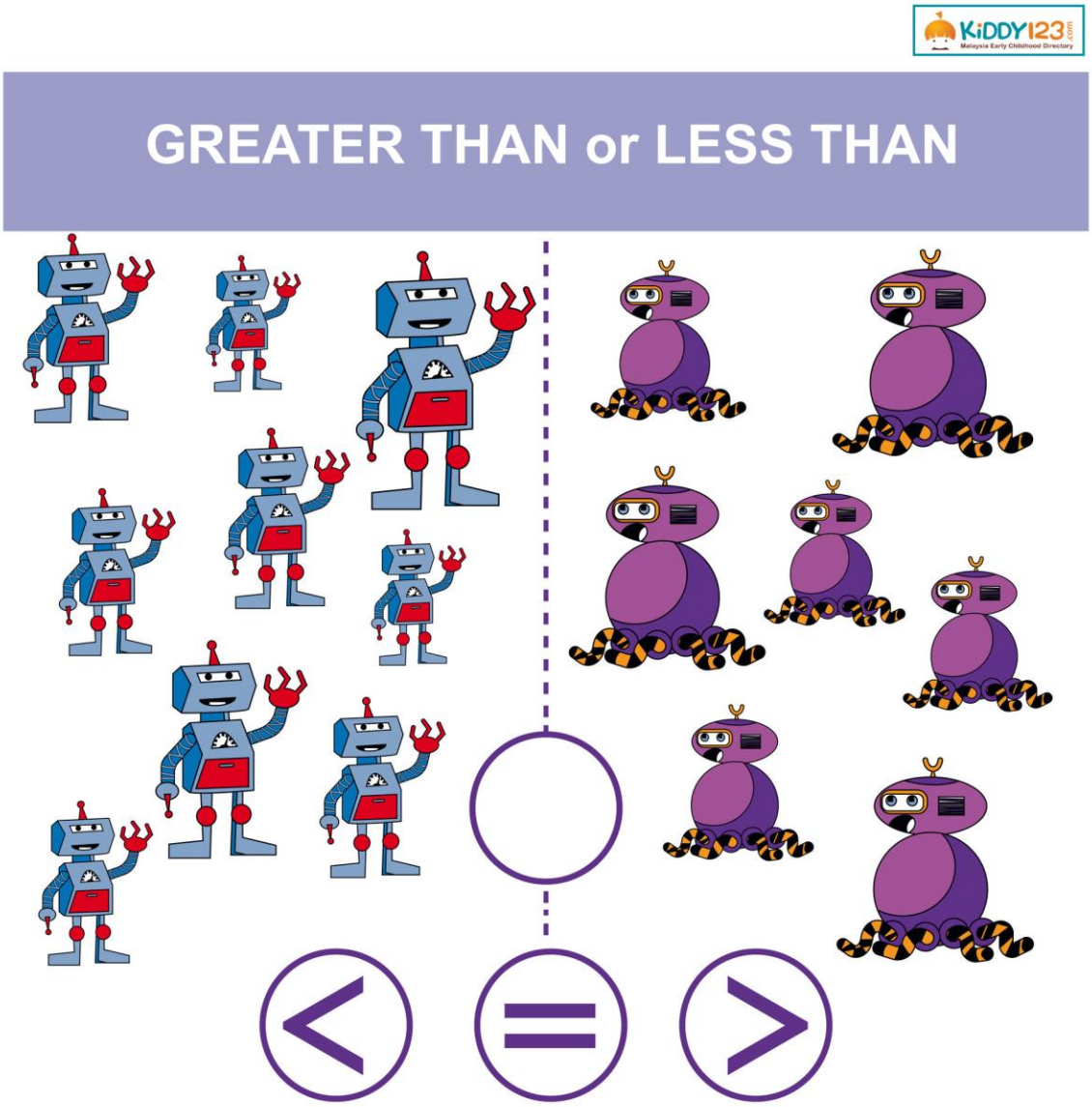

Write the symbol to show whether there are more robots than aliens or vice versa.

HOW MANY?

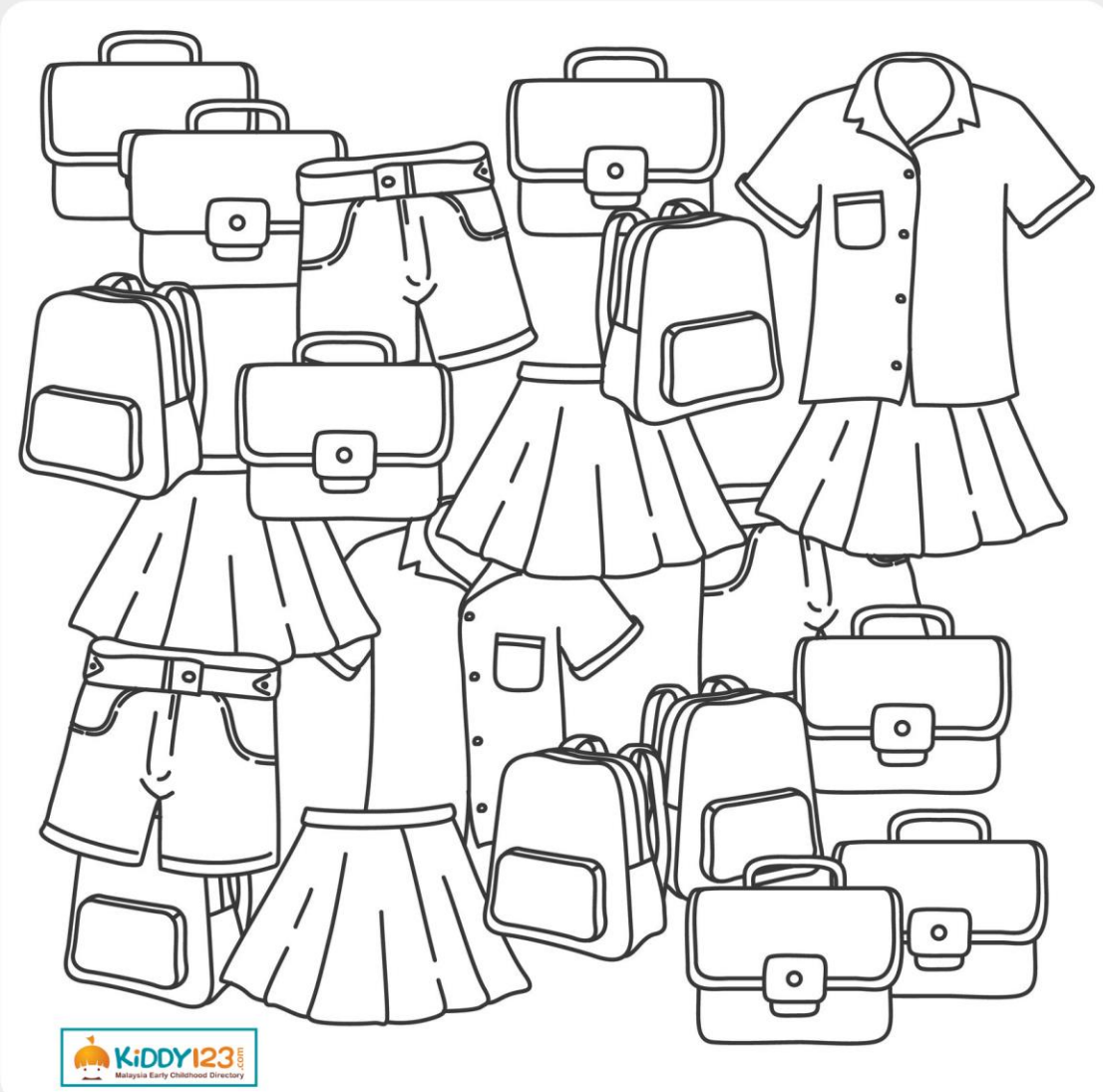

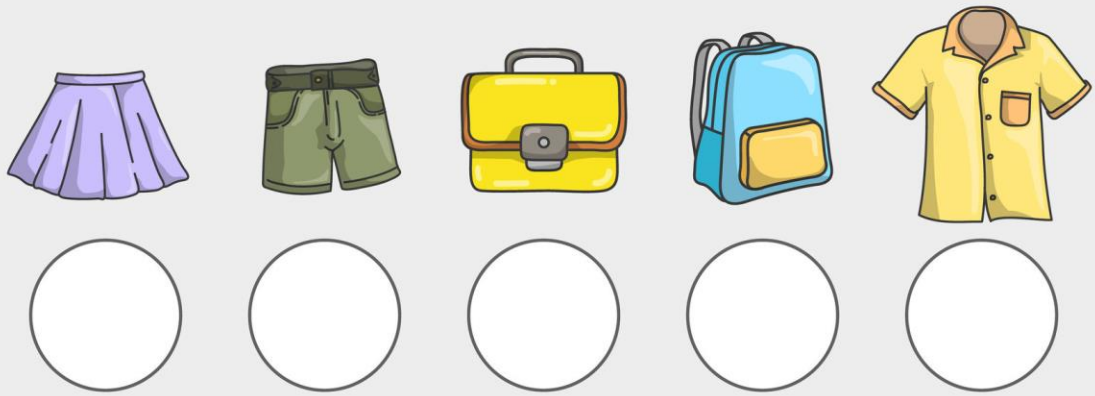

Count and write the number of objects in the circle.

Mathematical Maze

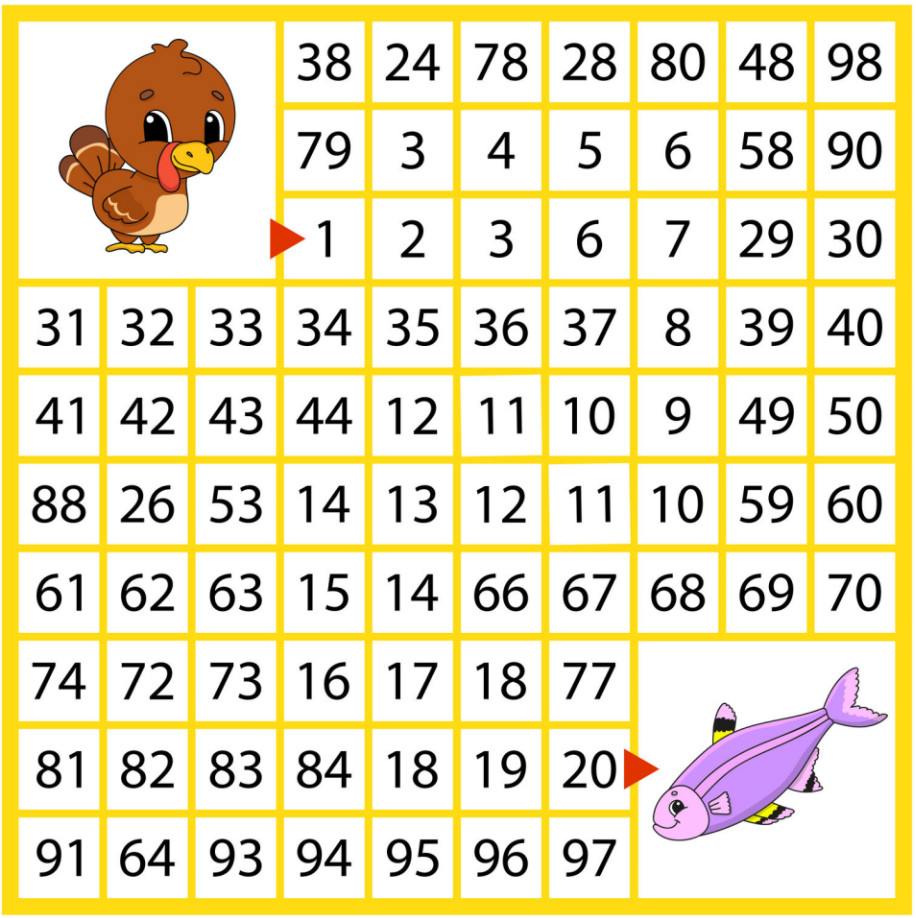

Help Mr. Turkey find its way to his fish friend by tracing the numbers from 1 to 20.

READ AND MATCH

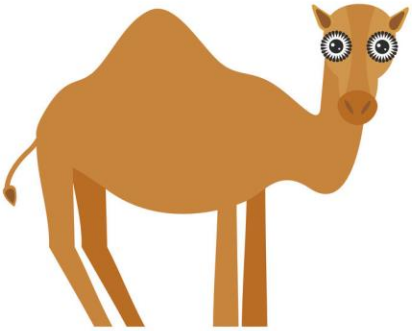

LION

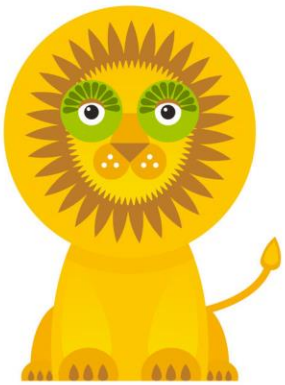

RACCOON

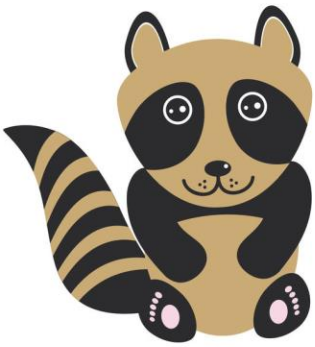

PANDA

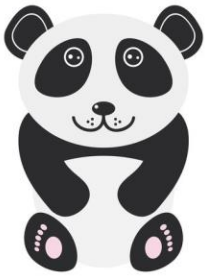

ELEPHANT

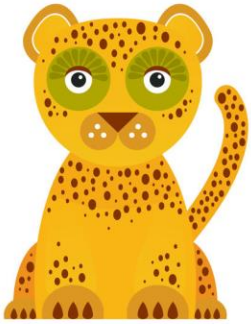

LEOPARD

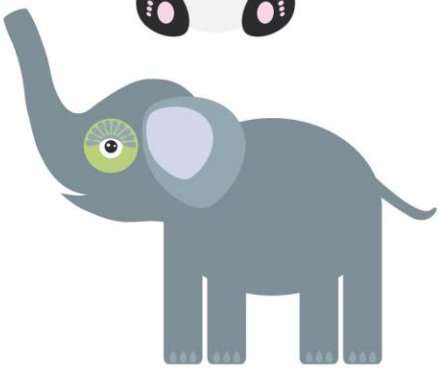

CAMEL

Match the animals to the correct names.

www.kiddy123.com © Copyright 2020 All Rights Reserved

Frog life cycle

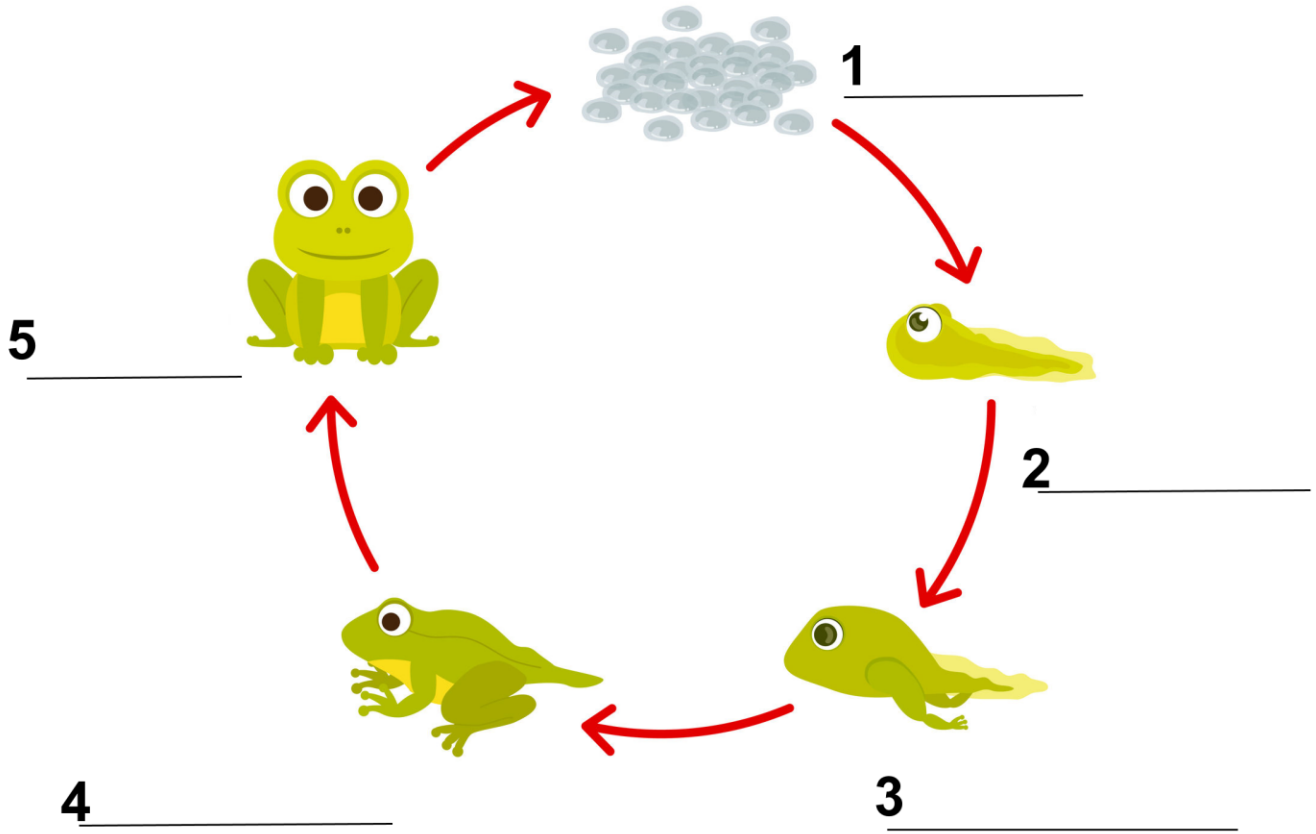

Fill in the blanks with the correct stages of a frog's life cycle.

(Froglet; Tadpole; Egg mass; Tadpole with legs; Adult frog)