KiDDY123.com
Malaysia Early Childhood Directory

Measurement Practice

Use the ruler to measure the school items and number the object from shortest to longest.

Example:

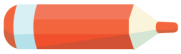
2.3 cm — 2

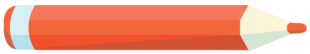
4 cm — 3

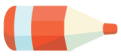
1.5 cm — 1

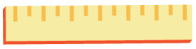
_____ cm ☐

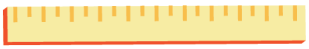
_____ cm ☐

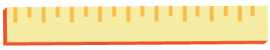
_____ cm ☐

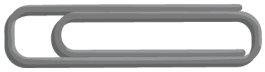
_____ cm ☐

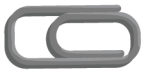
_____ cm ☐

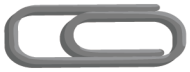
_____ cm ☐

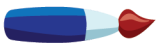
_____ cm ☐

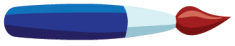
_____ cm ☐

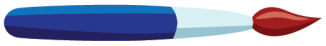
_____ cm ☐

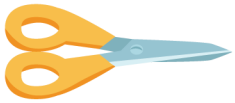
_____ cm ☐

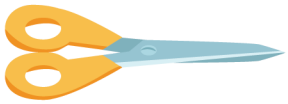
_____ cm ☐

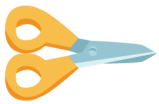
_____ cm ☐

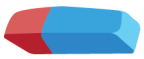
_____ cm ☐

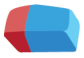
_____ cm ☐

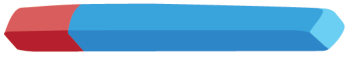
_____ cm ☐

Copyright © Kiddy123.com